SANT NIRANKARI PUBLIC SCHOOL

AVTAR ENCLAVE, PASCHIM VIHAR

CLASS VII

ENGLISH WORKSHEET-I

CH- QUALITY

NAME:_____ ROLL NO._____

1. Fill in the blanks
   i. I knew him from the days of my extreme youth, because he made my___.
   ii. The shop had a certain quiet distinction. There was no sign upon it other than the name of Gessler Brothers; and in the window_____.
   iii. Without a word he would leave me____he came, or into the other portion of the shop, and I would continue to rest in the wooden chair_____of his trade.
2. State true of false
   i. Mr. Gessler was a baker.
   ii. Mr. Gessler was an Englishman
   iii. The writer asked Mr. Gessler to make him Russian- leather boots.
   iv. The last pair that the writer got from Mr. Gessler had creaked and Mr. Gessler declined to admit it.
3. What did Mr. Gessler do?
4. How do we know that Mr. Gessler was not an Englishman?
5. What was the distinction of Mr. Gessler's shop?
6. How does Mr. Gessler find that the author was not comfortable in the boots he gave him?
7. When the author says Mr Gessler, that last pair of boots creaked, you know", what was Mr. Gessler's reaction?
8. Was Mr. Gessler angry after knowing that the author showed him the wrong boots?
9. How did Mr. Gessler feel about big firms?

SANT NIRANKARI PUBLIC SCHOOL
AVTAR ENCLAVE
CLASS - VII
ENGLISH WORKSHEET-II
CH- FUTURE TENSE

NAME: ROLL NO.

Q1. Fill the blanks by using the correct verb forms considering the structures of simple future tense.

1. It ……. today in the evening. **(Rain)**
2. Children ……. a game tomorrow. **(Play)**
3. Worker ……. not ……. the work. **(Do)**
4. A snake ……. not ……. you until it is disturbed. **(Bite)**
5. ……. we ……. there? **(Sit)**

Q2. Fill in the blanks using the correct forms of verbs according to the correct structure of future continuous tense.

1. Government ……. a new dam. **(Build)**
2. Girls ……. not ……. this book. **(Use)**
3. …….. she ……. to operate computer? **(Learn)**
4. Manoj and Ajay ……. business. **(start)**
5. The driver ……. not ……. the bus. **(Drive)**

SANT NIRANKARI PUBLIC SCHOOL

AVTAR ENCLAVE

CLASS VII

ENGLISH WORKSHEET-III

CH- GOLU GROWS A NOSE

NAME:_____ ROLL NO._____

1. Which wild animal has a trunk?
2. Who is Golu in the story?
3. How big was Golu's nose?
4. What did Golu ask the ostrich?
5. What did Golu ask the hippopotamus?
6. Who does Golu meet one day?
7. Who did Golu find on his way to the Limpopo River?
8. How did Golu reach the Limpopo River?
9. How did crocodile convince Golu that he is the crocodile?
10. How did the crocodile trap Golu?
11. What happened to Golu's nose when he was being dragged by the crocodile into the river? How does it help Golu later?

SANT NIRANKARI PUBLIC SCHOOL
AVTAR ENCLAVE
CLASS - VII
ENGLISH WORKSHEET-IV
CH- MODALS

NAME: ROLL NO.

Q1. Complete the following sentences using appropriate modal auxiliaries.

1. I don't think that I ……. be able to go. (will / should / can)

2. He ……. not go unless you throw him out. (shall / will)

3. You …….. to obey the rules. (must / should / ought)

4. I wish you …….. tell me earlier. (would / should / must)

5. …….. I help you? (Would / Should / Will)

6. He said that I ……. use his phone whenever I wanted. (can / could / may)

7. I …… him, so I sent him a message. (needn't to see / didn't need to see / needn't have seen)

8. ……. you show me the way to the railway station? (Should / Could / Might)

9. He …….. be an atheist but now he is a true believer. (would / used to / ought to)

10. You …… light a match for the room is full of gas. (must not / need not / will not)

SANT NIRANKARI PUBLIC SCHOOL
AVTAR ENCLAVE
CLASS - VII
ENGLISH WORKSHEET-V
CH- ACTIVE AND PASSIVE

NAME: ROLL NO.

Q1. Sentences are given in the active voice. Change them into the passive voice.

1. Rama loves Sita.

2. My sister writes beautiful poems.

3. The carpenter is making a table.

4. The children are flying kites.

5. I have sent the parcel.

6. A girl from Tamil Nadu has won the first prize.

7. The watchman opened the gate.

8. The cat drank the milk.

9. The volunteers were helping the wounded people.

10. The children were singing a song.

11. They had challenged the verdict.

12. She had won the first prize.

Page No.
Date

संत निरंकारी पब्लिक स्कूल
अवतार एन्क्लेव
कक्षा - सातवीं विषय - हिंदी (वसंत)
पा० - शाम : एक किसान
वर्कशीट - 15

प्र-1 निम्नलिखित प्रश्नों के उत्तर लिखो।

(क) कविता में किसान ने किसका साफा बाँधा हुआ है?

(ख) कविता में सूरज किस भाँति दिख रहा है?

(ग) पहाड़ के नीचे बहती हुई नदी कैसी प्रतीत होती है?

(घ) 'शाम - एक किसान' के रचयिता कौन हैं?

(ङ) झुंड में बैठी भेड़ों जैसा क्या प्रतीत हो रहा है?

(च) कविता में दर्शाए गए प्राकृतिक दृश्य में पहाड़ कैसा दिखाई दे रहा है?

Scanned with Ca

Page No.
Date

संत निरंकारी पब्लिक स्कूल
अवतार एन्क्लेव
कक्षा - सातवीं विषय - हिंदी (वसंत)
पाठ - चिड़िया की बच्ची
वर्कशीट - 16

प्र-1 निम्नलिखित शब्दों में उचित प्रत्यय जोड़कर नए शब्द बनाइए -

शब्द		प्रत्यय		नया शब्द
(क) मित्र	+	_____	=	_____
(ख) समीप	+	_____	=	_____
(ग) प्रकाश	+	_____	=	_____
(घ) चतुर	+	_____	=	_____
(ङ) प्रकृति	+	_____	=	_____

प्र-2 निम्नलिखित शब्दों के दो-दो पर्यायवाची शब्द लिखिए -
(क) बगीचा
(ख) सोना
(ग) फूल

प्र-3 'पर' शब्द को तीनों अर्थों में अलग-अलग वाक्य में प्रयोग कीजिए।
(क) पर = ऊपर = _____
(ख) पर = पंख = _____
(ग) पर = किंतु = _____

Scanned with Ca

Page No.
Date

संत निरंकारी पब्लिक स्कूल
अवतार एन्क्लेव
कक्षा - सातवीं विषय - हिंदी (वसंत)
पाठ - अपूर्व अनुभव
वर्कशीट - 17

20

निम्नलिखित गद्यांश को पढ़कर प्रश्नों के उत्तर दीजिए।

बच्चे अपने-अपने पेड़ को निजी संपत्ति मानते थे। किसी दूसरे के पेड़ पर चढ़ना हो तो उससे पहले पूरी शिष्टता से, "माफ़ कीजिए, क्या मैं अंदर आ जाऊँ?" पूछना पड़ता था। यासुको-चान को पोलियो था, इसलिए वह न तो किसी पेड़ पर चढ़ पाता था और न किसी पेड़ को निजी संपत्ति मानता था। अतः तोतो-चान ने उसे अपने पेड़ पर आमंत्रित किया था। पर यह बात उन्होंने किसी से नहीं कही, क्योंकि अगर बड़े सुनते तो ज़रूर डाँटते।

(i) यह किस देश की कहानी है?
(ii) बच्चे किसे अपनी निजी संपत्ति मानते थे?
(iii) किसी दूसरे पेड़ पर चढ़ने के लिए बच्चों को क्या करना पड़ता था?
(iv) यासुको-चान पेड़ पर क्यों नहीं चढ़ पाता था?

Scanned with Ca

संत तिरुवल्लुवर पब्लिक स्कूल
आनन्द अपार्टमेंट
कक्षा सातवीं, विषय हिंदी लेखनकला
पाठ - संज्ञा पूर्णांक - 12

निम्नलिखित शब्दों से सामान्य संज्ञा बनाइए -
निकट
इकट्ठा
लाल
समीप

निम्नलिखित वाक्यों में से उचित संज्ञा शब्द छाँटिए तथा उनके भेद लिखिए -
बहादुर में शालीनता का है।
गायों का झुंड अचानक दौड़ने लगा।
पीतल के बर्तन बहुत महँगे होते हैं।

संज्ञा किसे कहते हैं? उसके भेदों के नाम भी बताइए।

Scanned with Ca

Date

संत निरंकारी पब्लिक स्कूल
अवतार एन्क्लेव
कक्षा - सातवीं, विषय - हिंदी (व्याकरण)
पाठ - लिंग, वचन और कारक
वर्कशीट - 14

प्र-1 निम्नलिखित शब्दों का लिंग परिवर्तन करो -
(क) छिपकली
(ख) मादा भेड़िया
(ग) बैल
(घ) धनवान
(ङ) कवि

प्र-2 निम्नलिखित शब्दों के वचन बदलिए -
(क) वधू
(ख) पाठक
(ग) मकड़ी
(घ) माला
(ङ) कर्मचारी

प्र-3 निम्नलिखित कारक चिह्नों का प्रयोग कर वाक्य बनाइए -
(क) में
(ख) ने
(ग) अरे

Scanned with Ca

Page No.
Date

संत निरंकारी पब्लिक स्कूल
अवतार एन्क्लेव
कक्षा - सातवीं विषय - हिंदी (व्याकरण)
पाठ - सर्वनाम
वर्कशीट : 20

प्र-1 वाक्यों में सर्वनाम शब्द रेखांकित कर भेद का नाम लिखिए -
(क) तुम्हारे लिए भैया उपहार लाए हैं।
(ख) किसान ने अपनी मदद आप की।
(ग) समीर को मेले में कौन मिला था?
(घ) जिसने ~~[illegible]~~ की, उसने सही उत्तर दिए।

प्र-2 निम्नलिखित वाक्यों में से सर्वनाम बताइए -
(क) मैं स्कूल जाता हूँ।
(ख) रोहित अच्छा लड़का है, वह ईमानदार है।
(ग) राम कुछ लिख रहा है।
(घ) दरवाज़े पर कोई खड़ा है।
(ङ) मैं अखबार पढ़ता हूँ।

प्र-3 सर्वनाम किसे कहते हैं? सर्वनाम के भेदों के नाम बताइए।

Scanned with Ca

SANT NIRANKARI PUBLIC SCHOOL
AVTAR ENCLAVE
PASCHIM VIHAR
ASSIGNMENT
CLASS VII
Mathematics
CHAPTER – PROPERTIES OF PARALLEL LINES

1. Fill in the blanks:
   a) Two _____ are said to form linear pair of the angels if their non common arms are two opposite rays.
   b) if a ray stands on a line then the sum of the adjacent angles so formed is _____.
   c) The sum of all angles around a point is _____.
   d) An angle which is equal to its complement is _____.
   e) Two angles are called a pair of _____ if their arms form two pairs of opposite rays.
   f) If two lines intersect then the Vertically opposite angles are _____
   g) A line which intersects two or more lines at distinct points is called a _____
   h) You can draw _____ transversals on a line.
   (i) If two lines are intersected by a transversal such that any pair of corresponding angles are equal then the lines are _____
2. Two parallel lines l and m are intersected by a transversal t. If the interior angles on same side of transversal are $(2x-8)°$ and $(3x-7)°$. Find the measure of these angles.
3.

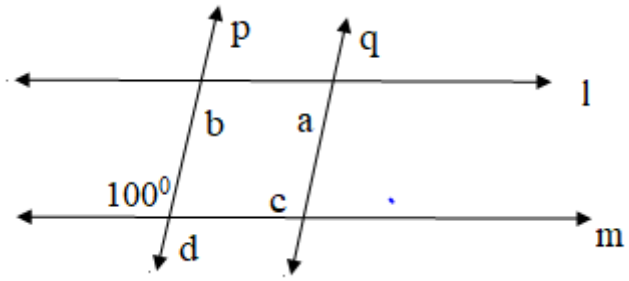

In the given fig. l is parallel to m and p ll q. Find the measure of each of the angles a,b,c,d.

4.

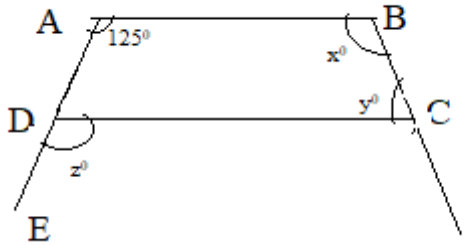

In the given figure below. AB II CD and AD is produced to E so that $\angle BAE=125°$. If $\angle ABC=x°$, $\angle BCD=y°$ and $\angle CDE=z°$ and $\angle ADC=x°$ Find the values of x,y and z

5.

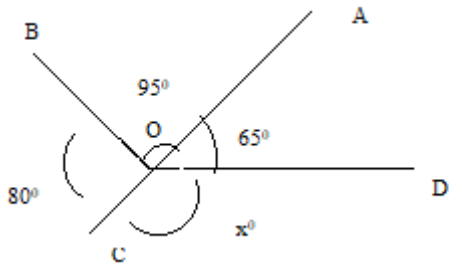

In the given below figure rays OA,OB,OC and OD intersect at a point. Find the value of x

6. True and False statement
   a. Sum of two complementary angles is 180°.
   b.Sum of two supplementary angles is 180°.
   c. Sum of interior angles on the same side of a transversal with two parallel lines is 90°.
   d. Vertically opposite angles are equal.
   e. A linear pair may have two acute angles
   f. Two supplementary angles are always obtuse angles
7.

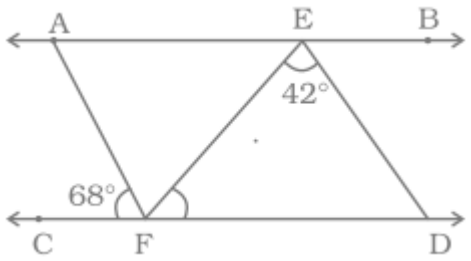

In below figure , AB||CD, AF||ED, ∠AFC=68° and ∠FED=42° Find ∠EFD

8.

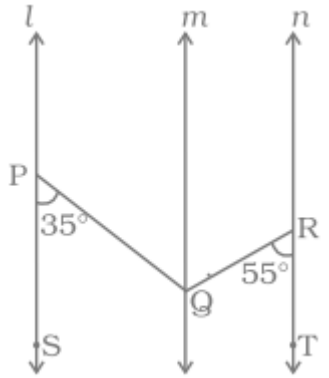

In below figure, l ||m ||n. ∠ QPS = 35° and ∠ QRT = 55°. Find ∠PQR

9.

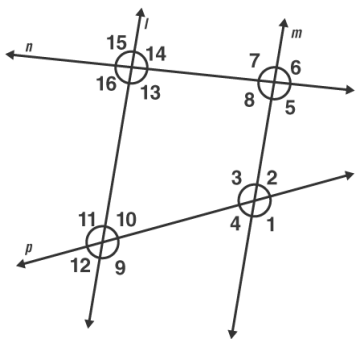

Fig.61

The line n is transversal to line l and m in Fig. 61. Identify the angle alternate to ∠13, angle corresponding to ∠15, and angle alternate to ∠15.

10.

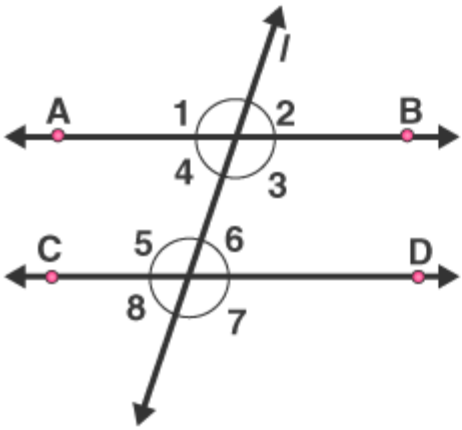

Fig. 68

In Fig. 68, AB ∥ CD and ∠1 and ∠2 are in the ratio of 3: 2. Determine all angles from 1 to 8.

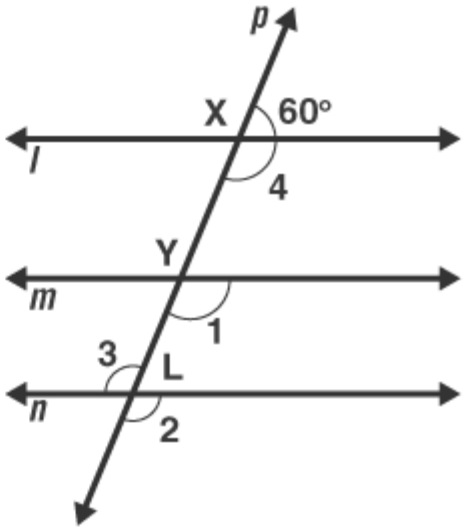

Fig. 69

11. In Fig. 69, l, m and n are parallel lines intersected by transversal p at X, Y and Z respectively. Find ∠1, ∠2 and ∠3.

SANT NIRANKARI PUBLIC SCHOOL
AVTAR ENCLAVE
PASCHIM VIHAR
ASSIGNMENT
CLASS VII
Mathematics
CHAPTER – UNITARY METHOD

1. The cost of 7 toys is $ 294. Find the cost of 2 toys.

2. Mike can walk 128 km in 16 hours. What distance can he walk in 3 hours?

3. The cost of 12 kg of sugar is $ 240. What will be the cost of 3 kg of sugar?

4. 12 registers cost $ 720. Find the cost of 5 registers.

5. A train covers 828 km in 9 hours. What distance will it cover in 6 hours?

6. The annual rent of a house is $ 3600. Find the rent of 5 months.

7. Ron earns $ 840 in a week. How much will he earn in 36 days?

8. The cost of 9 liters of petrol is $ 378. How much will 15 litres of petrol cost?

9. The salary of 12 workers is $ 3732. What will be the salary of 5 workers?

10. The cost of 8 kg of ghee is $ 904. What will be the cost of 14 kg of ghee?

11. 2 school bags cost $ 276. Find the cost of 88 such bags.

12. A bicycle factory produces 1505 bicycles in a week. How many bicycles will it produce in 30 days?

13. Derek earns $ 48000 in 3 months. What is his annual income?

14. In a hostel, 120 students consume 2160 kg of rice per month. How much rice will be consumed by 80 students in a month?

15. 5 buses carry 325 passengers. How many passengers can be carried by 8 such buses?

16. A family consumes 30 kg of sugar in 15 days. How much sugar will be consumed in 275 days?

SANT NIRANKARI PUBLIC SCHOOL
AVTAR ENCLAVE
PASCHIM VIHAR
ASSIGNMENT
CLASS VII
Mathematics
CHAPTER – UNITARY METHOD

1. 12 farmers harvest the crops in the field in 20 hours. How many workers will be required to do the same work in 15 hours?

2. 2 men or 3 women can earn $192 in a day. Find how much 5 men and 7 women will earn in a day?

3. The weight of 56 books is 8 kg. What is the weight of 152 such books? How many such books weigh 5 kg?

4. John types 450 words in half an hour. How words would he type in 7 minutes?

5. A worker is paid Rs.750 for 6 days' work. If he works for 23 days, how much will he get?

6. A water tank can be filled in 7 hours by 5 equal sized pumps working together. How much time will 7 pumps take to fill it up?

7. 15 masons can build the wall in 20 days. How many masons will build the wall in 12 days?

8. 76 persons can complete the job in 42 days. In how many days will 56 persons do the same job?

9. In a camp, there are provisions for 400 persons for 23 days. If 60 more persons join the camp, find the number of days the provision will last?

10. If 10 workers, working for 4 hours complete the work in 12 days, in how many days will 8 workers working for 6 hours complete the same work?

11. The freight for 75 quintals of goods is Rs. 375. Find the freight for 42 quintals.

12. A car travels 228 km in 3 hours.

(a) How long will it take to travel 912 km?

(b) How far will it travel in 7 hours?

Page No.
Date :

संत निरंकारी पब्लिक स्कूल
अवतार एन्क्लेव
कक्षा - सप्तम
विषय - संस्कृत

कार्य पत्रिका

वस् - (रहना)

लट् लकार

पुरुषः	एकवचनम्	द्विवचनम्	बहुवचनम्
प्र० पु०	वसति	_____	वसन्ति
म० पु०	_____	वसथः	_____
उ० पु०	वसामि	_____	वसामः

लृट् लकार

प्र० पु०	वत्स्यति	_____	वत्स्यन्ति
म० पु०	_____	वत्स्यथः	_____
उ० पु०	वत्स्यामि		वत्स्यामः

लङ् लकार

प्र० पु०	_____	अवसताम्	_____
म० पु०	अवसः	_____	अवसत
उ० पु०	_____	अवसाव	_____

लोट् लकार

प्र० पु०	वसतु	_____	वसन्तु
म० पु०	_____	वसतम्	_____
उ० पु०	वसानि	_____	_____

विधिलिङ् लकार

प्र० पु०	वसेत्	_____	वसेयुः
म० पु०	_____	वसेतम्	_____
उ० पु०	वसेयम्		वसेम

Page No.
Date :

संत निरंकारी पब्लिक स्कूल
अवतार एन्क्लेव
कक्षा - सप्तम
विषय - संस्कृत

कार्य पत्रिका

1. शब्दरूप
किम् (पुल्लिंग)

विभक्तिः	एकवचनम्	द्विवचनम्	बहुवचनम्
प्रथमा	कः	_____	के
द्वितीया	_____	कौ	कान्
तृतीया	केन	_____	कैः
चतुर्थी	_____	काभ्याम्	_____
पंचमी	कस्मात्	_____	केभ्यः
षष्ठी	_____	कयोः	_____
सप्तमी	कस्मिन्	_____	केषु

2. संख्या संस्कृते लिखत।

२६ -
२९ -
30 -
35 -
37 -
38 -
५० -
५२ -
५५ -
45 -
46 -
४९ -
50 -

Page No.
Date :

संत निरंकारी पब्लिक स्कूल
अवतार एन्क्लेव
कक्षा - सप्तम
विषय - संस्कृत

कार्य पत्रिका

पाठ-४ त्रिवर्णः ध्वजः

1. आम्/न इति लिखत।
(क) अस्माकं राष्ट्रध्वजे त्रयवर्णाः सन्ति। ☐
(ख) ध्वजे हरितवर्णः शान्तेः प्रतीकः अस्ति। ☐
(ग) ध्वजे केशरवर्णः शक्त्याः सूचकः अस्ति। ☐
(घ) चक्रे त्रिंशत् अराः सन्ति। ☐
(ङ) चक्रं प्रगतेः द्योतकम्। ☐

2. एकपदेन उत्तरत।
(क) अस्माकं ध्वजे कति वर्णाः सन्ति?
(ख) त्रिवर्णे ध्वजे शक्त्याः सूचकः कः वर्णः?
(ग) अशोक चक्रं कस्य द्योतकम् अस्ति?
(घ) त्रिवर्णः ध्वजः कस्य प्रतीकः?

3. प्रश्ननिर्माणं कुरुत।
(क) अस्माकं त्रिवर्णध्वजः विश्वविजयी भवेत्।
(ख) स्वधर्मात् प्रमादं वयं न कुर्याम।
(ग) एतत् सर्वम् अस्माकं नेतॄणां सद्बुद्धेः सत्फलम्।
(घ) शत्रूणां समक्षं विजयः सुनिश्चितः भवेत्।

Page No.
Date :

संत निरंकारी पब्लिक स्कूल
अवतार एन्क्लेव
कक्षा - सप्तम
विषय - संस्कृत

कार्य पत्रिका

अपठित गद्यांश

वसन्तर्तुः चैत्रमासे आगच्छति। नानावर्णानि पुष्पाणि विकसन्ति। पुष्पेषु भ्रमराः गुञ्जन्ति। वृक्षेषु खगाः कूजन्ति। तित्तिलिकाः पुष्पात् पुष्पं भ्रमन्ति। वायुः सुगन्धितः अस्ति। वायुः मन्दं मन्दं वहति। वसन्तः 'ऋतुराजः' इति नाम्ना अपि प्रसिद्धः अस्ति। अस्यामेव ऋतौ होलिकोत्सवः, वसन्तोत्सवः, सरस्वत्याः पूजनं चादयः उत्सवाः मान्यन्ते।

1. एकपदेन उत्तरत।
(क) कः सुगन्धितः अस्ति?
(ख) वसन्तर्तुः कदा आगच्छति?

2. पूर्णवाक्येन उत्तरत।
(क) वसन्तः केन नाम्ना अपि प्रसिद्धः अस्ति?
(ख) तित्तिलिकाः कुत्र भ्रमन्ति?

3. विकल्पेभ्य शुद्धम् उत्तरं चिनुत।
(क) 'तीव्रम्' इति पदस्य किं विलोमपदं अत्र प्रयुक्तम्?
(i) सुगन्धितः (ii) मन्दं (iii) प्रसिद्धः

(ख) 'खगाः' इति पदस्य क्रियापदम् अत्र किम्?
(i) गुञ्जन्ति (ii) भ्रमन्ति (iii) कूजन्ति

SANT NIRANKARI PUBLIC SCHOOL, AVTAR ENCLAVE

CLASS : VII

P+C Worksheet

Ch: Wind , Storm and Cyclones

Q.1 Fill in the blanks

a) warm air is_____than cold air.

b) _____blow at a speed of 89-102 km hour.

c)_____used to measure direction of wind.

d) A violent tornado can travel at speeds of about_____km/hr.

e) The main cause of wind movement is uneven _____ on the earth.

Q.2 Multiple choice ques

a) Which among the following exert atmospheric pressure?

i) Land

ii) Water

iii) Air

iv) All of these

b) Compared to plains, the atmospheric pressure on hills is

i) More

ii) Less

iii) Same

iv) Constant

c) The wind speed is measured by

i) Wind vane

ii) Barometer

iii) Anemometer

iv) Hygrometer

d) Which of the following place is most likely to be affected by a cyclone?

(a) Mumbai

(b) Puri

(c) Goa

(d) Porbandar

e) The central calm area of a cyclone is called

i) Core

ii) Eye
iii) Midpoint
iv) None of these

f) A fire alarm usually detects smoke in case of fire. Where should such an alarm be placed in a room?
(a) Near the door
(b) On the floor
(c) On the ceiling
(d) On the wall

SANT NIRANKARI PUBLIC SCHOOL, AVTAR ENCLAVE

CLASS : VII

P+C Worksheet

Ch: Wind Storm and Cyclones

Question 1
Match the following –

a) High Wind Speed	i) Rises up
b) Wind Current	ii) Exerts a force of pressure
c) Hot Air	iii) Uneven heating of land
d) Atmosphere	iv) Reduced air pressure
e) Air Pressure	v) decreases with increase in temperature

Q.2
Very short answer type questions –
a) How is air pressure affected with change in attitude?
b) How is air pressure affected with increase in wind speed?
c) Why does a strip of paper rise after blowing over its surface?
d) What is a cyclone?
e) What causes cyclone?

Sant Nirankari Public School, Avtar Enclave
Class 7 Biology Worksheet

Q1 True or False

1-Forest protect the soil from erosion

2- Plants and animals in a forest are not dependent on one another

3- Forests influence the climate and watercycle

4- Soil helps forests to grow and regenerate

Q2 Fill in the blanks

1. The insects, butterflies, honeybees and birds help flowering plants in ___
2. A forest is a purifier of ___ and ___
3. Herbs form the ___ layer in the forest.
4. The decaying leaves and animals droppings in a forest enrich the ___

Q3 What happens if an animal dies in the forest?

Q4 Which of the following is not a forest product?

1) Gum 2) Plywood 3) Sealing wax 4) Kerosene

Q5 Microorganisms act upon the dead plants to produce

1) Sand 2) Mushrooms 3) Humus 4) Wood

Q6 What is known as a crown of a tree?

SANT NIRANKARI PUBLIC SCHOOL

AVTAR ENCLAVE

CLASS –VII

SUBJECT – SOCIAL SCIENCE

HISTORY-CH 5 (ARCHITECTURE AS POWER)

WORKSHEET -1

Q1. Fill in the blanks.

i. _____ temples are built by the Chandellas.
ii. The famous Sun temple was built by _____ .
iii. Akbar built _____ Fort on the banks of river Yamuna.
iv. _____ was popularly called the Prince of Builders.
v. The _____ is the biggest mosque in India built by Shahjahan.

Q2. Give one word for the following.

i. The place where Sikh Shrine Golden Temple is located.
ii. Name the paintings done on the walls.
iii. The place known for Havelis in India.
iv. Name the largest dome of the world.
v. Where is the tomb of Itmad-ud-Daulah located?

Q3. Answer the following questions briefly.

i. What were the two forms of architecture used by the Mughals?
ii. Why did the architecture decline during Aurangzeb's reign?
iii.

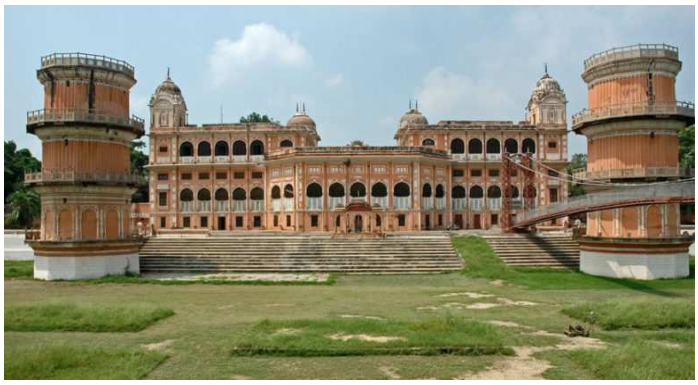

Identify the building and its location.

SANT NIRANKARI PUBLIC SCHOOL

AVTAR ENCLAVE

CLASS –VII

SUBJECT – SOCIAL SCIEENCE

GEOGRAPHY- CH 4 THE ATMOSPHERE

WORKSHEET -2

Q1. Fill in the blanks.

i. The Air has _____ % nitrogen and _____ % oxygen.
ii. Our atmosphere is divided into ____ layers.
iii. Green plants produce _____ during the process of photosynthesis.
iv. Aircrafts usually fly in _____ layer.
v. On the Celsius scale the water freezes at ____ and boils at _____ .

Q2. State whether each of the following statements is True or False.

i. Climate can change from day to day.
ii. Heavy air rises up and creates a high pressure area.
iii. Ultraviolet rays are harmful for living beings.
iv. The layer of atmosphere lying above Mesosphere is Ionosphere.

Q3. Distinguish between.

i. Trade winds and Anti – trade winds
ii. Torrid and Frigid zone
iii. Mesosphere and Ionosphere

Q4. Draw a diagram of the composition of Air.

SANT NIRANKARI PUBLIC SCHOOL

AVTAR ENCLAVE

CLASS –VII

SUBJECT – SOCIAL SCIENCE

CIVICS –CH 3 UNDERSTANDING MEDIA

WORKSHEET -3

Q1. Fill in the blanks.

i. _____ is one of the cheapest means of communication.
ii. _____ was the first state to have passed the Right to Information Act.
iii. Promoting _____ is the most important motive of a large enterprise.
iv. Advertising is of two types _____ and _____ .
v. Consumer complaints and grievances are addressed at _____ _____ .

Q2. Match the columns.

i.	Consumers	a) They aim to get people to buy a particular brand.
ii.	Producers	b)They promote products through advertisements
iii.	Advertisements	c) They use an article produced
iv.	Cricket heroes and film stars	d) They are trademarks.
v.	Brands	e) They produce commodities.

Q3. Answer the following questions briefly.

i. Write any one disadvantage of advertisements.
ii. Why do companies show the advertisements again and again?
iii. What is the purpose of social advertising?

Activity -

Q4. Prepare a poster and write a slogan for saving the Environment on it.

SANT NIRANKARI PUBLIC SCHOOL

AVTAR ENCLAVE

CLASS –VII

SUBJECT – SOCIAL SCIENCE

GEOGRAPHY - CH 5 WATER

WORKSHEET -4

Q1. Fill in the blanks.

i. _____ is the process by which water vapour changes into water.
ii. Frozen rain drops are called _____ .
iii. About _____ % of water is found in oceans, seas and gulfs.
iv. _____ is the deepest part of the earth.
v. Tides are caused by the _____ pull of the moon.

Q2. Write True or False for the following statements.

i. High tides are helpful in navigation.
ii. The sun's heat causes rainfall.
iii. Ocean currents influence rainfall.
iv. Monsoon rainfall is mainly a convectional rainfall.
v. Arctic ocean is almost frozen and located near the North Pole.

Q3. Answer the following questions briefly.

i. What is precipitation ?
ii. Which factors affect the movement of ocean water?
iii. Ocean water is salty. Give reason.

Activity –

Q4. Draw a neat well labelled diagram of a Water Cycle.